PROJECT WORK

SESSION 2024–25

CLASS – II (TWO)

==========

PROJECT WORK (SUBMISSION DATE: 1st July, 2024)

==========

ENGLISH LANGUAGE

(Total Marks : 20)

Question 1)

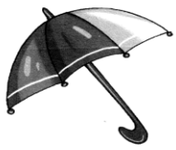

Fill in the blanks with a or an- [8]

(a) _____ umbrella

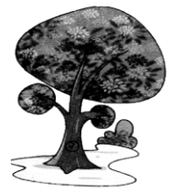

(e) _____ tree

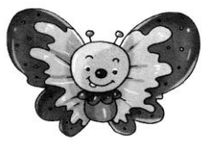

(b) _____ butterfly

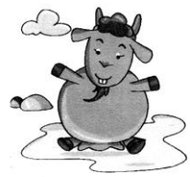

(f) _____ goat

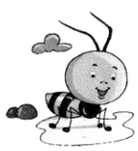

(c) _____ ant

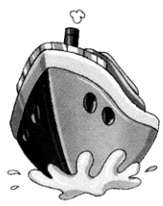

(g) _____ ship

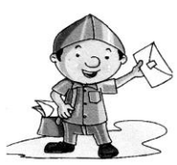

(d) _____ postman

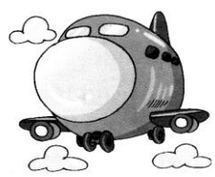

(h) _____ aeroplane

Question 2) Tick the correct plural- [6]

(a)	childrens	☐	children	☐
(b)	tooth	☐	teeth	☐
(c)	deers	☐	deer	☐
(d)	mouse	☐	mice	☐
(e)	feet	☐	feets	☐
(f)	geese	☐	goose	☐

Question 3) Match the questions to the statements- [4]

(a)	Where do you live?	(i)	My birthday is in June.
(b)	When is your birthday?	(ii)	That boy is my brother.
(c)	Who is that boy?	(iii)	I will wear the blue dress.
(d)	Which dress will you wear?	(iv)	I live in Assam.

Note: ½ mark is for each: Index, Acknowledgement. Bibliography and neatness of the project work.

ENGLISH LITERATURE

(Total Marks : 20)

Question 1) Write 8 lines of the poem 'Six Little Mice' and paste a picture relevant to it. [10]

Question 2) Write two rhyming words for each- [8]

(a) stock - _____ , _____

(b) need - _____ , _____

(c) get - _____ , _____
(d) keep - _____ , _____
(e) gold - _____ , _____
(f) child - _____ , _____
(g) run - _____ , _____
(h) ten - _____ , _____

Note: ½ mark is for each: Index, Acknowledgement, Bibliography and neatness of the project work.

HINDI LANGUAGE

प्रश्न सं. 1) किन्हीं चार वस्तुओं के नाम लिखकर उनके चित्र भी चिपकाइए अथवा बनाकर उनमें रंग भरिए। (4)

प्रश्न सं. 2) दिए गए शब्दों के दो–दो समान अर्थ वाले शब्द लिखिए तथा उनके चित्र भी चिपकाइए। (6)

(क) पेड़ ....
(ख) फूल ....
(ग) घर ....

प्रश्न सं. 3) 'मेरी माँ' शीर्षक पर आठ पंक्तियाँ लिखिए तथा उनका चित्र भी चिपकाइए। (8)

Note: ½ marks for each: Index (विषय सूची)**, Acknowledgement** (प्राक्कथन)**, Bibliography** (संदर्भ ग्रंथ सूची) **and neatness** (स्वच्छता)

HINDI LITERATURE

प्रश्न सं. 1) शब्द जाल में से चार चिड़ियों के नाम ढूँढ़कर लिखिए तथा उनके चित्र भी चिपकाइए। (4)

तो	ता	ती	मो
क	बू	त	र
ब	टे	र	मै
को	आ	ची	ना
को	थ	ल	क

_____
_____
_____
_____

प्रश्न सं. 2) शब्द बनाइए– (6)

(क) र + उ = रु → ई _____ , → कना _____ , → पया _____

(ख) र + ऊ = रू → प _____ , → माल _____ , → खा _____

प्रश्न सं. 3) अपनी पाठ्य पुस्तक से अपनी पसंदीदा कविता की आठ पंक्तियाँ लिखिए तथा उससे संबंधित चित्र भी चिपकाइए। (8)

Note: ½ marks for each: Index (विषय सूची)**, Acknowledgement** (प्राक्कथन)**, Bibliography** (संदर्भ ग्रंथ सूची) **and neatness** (स्वच्छता)

MATHEMATICS

(Total Marks : 20)

Question 1)

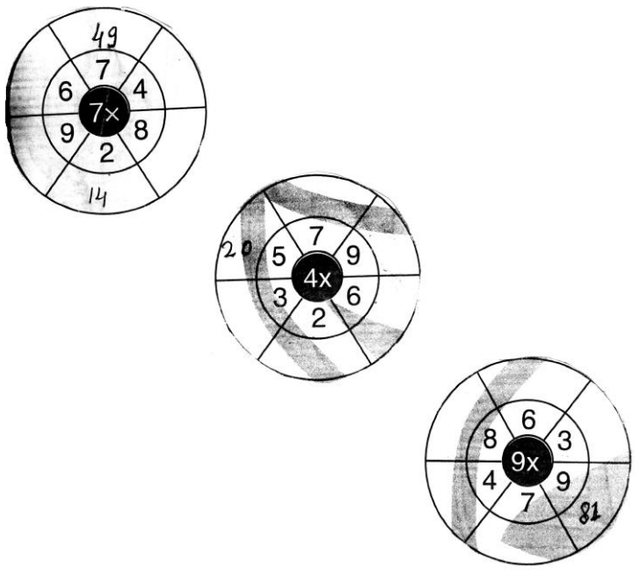

Complete the wheel as shown and colour the odd number with green and even number with red. [7]

Question 2)

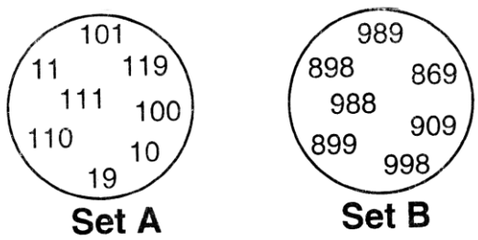

Choose the greatest number from set A and the smallest number from set B and find out the sum. [2]

Set A Greatest Number ☐ + Set B Smallest number ☐

Ans. Sum is equal to ☐

Question 3) Count forward from the given number and fill in the place holders. [4]

(a)

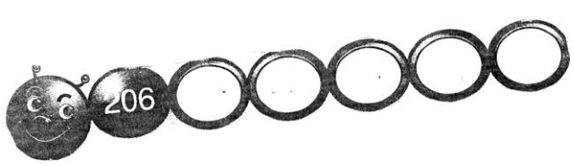

(b)

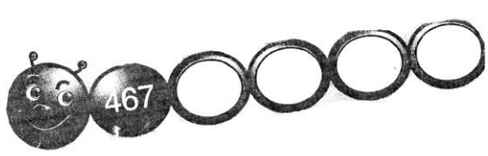

Question 4)

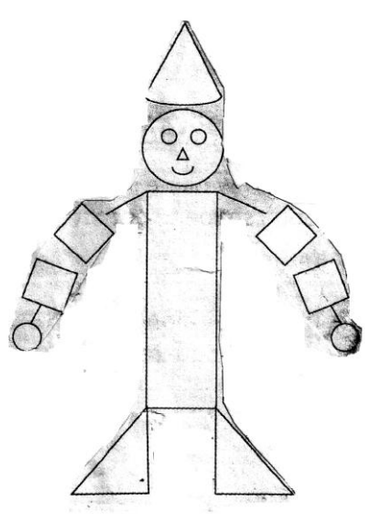

Count and colour the shapes with different colours. [5]

(a) Circles (Red) ☐
(b) Cones (Yellow) ☐
(c) Rectangles (Blue) ☐
(d) Squares (Green) ☐
(e) Triangles (Purple) ☐

Note: ½ mark for acknowledgement, ½ mark for index, ½ mark for bibliography ½ mark for neatness

ENVIRONMENTAL STUDIES

(Total Marks : 20)

Question 1) Circle the names of five internal organs of our body in the grid and paste their pictures. [5]

H	E	A	R	T	Y	E	R	T	L
C	S	T	O	M	A	C	H	J	U
X	B	R	A	I	N	J	D	K	N
S	F	R	W	Q	C	R	L	O	G
K	I	D	N	E	Y	S	S	P	S

Question 2) Name any two national festivals and two religious festivals. Paste their pictures. [4]

Question 3) Paste any four seeds we get from plants and write their names. [6]

Question 4) Draw and colour a source of water. [3]

Note: ½ marks for each – Index, Acknowledgement, Bibliography and Neatness.

COMPUTER STUDIES

(Total Marks : 20)

Question 1) Unjumble the following terms- [5]
(a) I N P R T E R _____
(b) M N T R I O O _____
(c) O U E E T C H S C R N _____
(d) H R D A D K S I _____
(e) P N E D R V E I _____

Question 2) Write one word for the following- [8]
(a) A device that is required for banking operations. _____
(b) A computer is used at schools for this purpose. _____
(c) This cannot be done using a computer. _____
(d) Ease of access to this helps students and teachers. _____

Question 3) Draw the picture of one input and one output device. [5]

Note: ½ Mark for each index, acknowledgement, bibliography and neatness.

ART & CRAFT

(Total Marks : 20)

ART

Question 1) Draw any five fruits and colour them. Write their names also.

CRAFT

Question 2) Make a beautiful photo frame by using recycled material.

COMMUNITY SERVICE

Question 3) Bring one Bathing kit beautifully packed including following object.
(i) Soap – 1
(ii) Shampoo (Sachet - 5)
(iii) Clips
(iv) Comb
(v) Small Towel